MUSC 1A – MIDTERM REVIEW WORKSHEET

SOLUTIONS

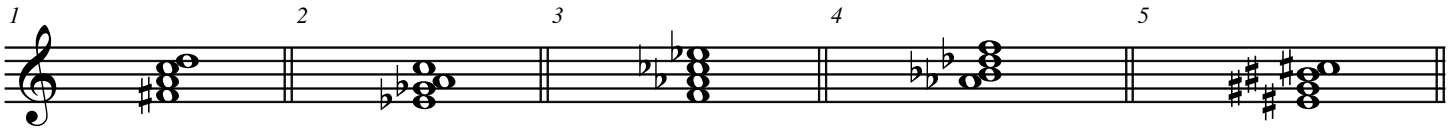

You have been given a set of chords; analyze their root and quality (example: CMm). Do not show any inversions.

DMm Add Fdm Bbmm C#MM

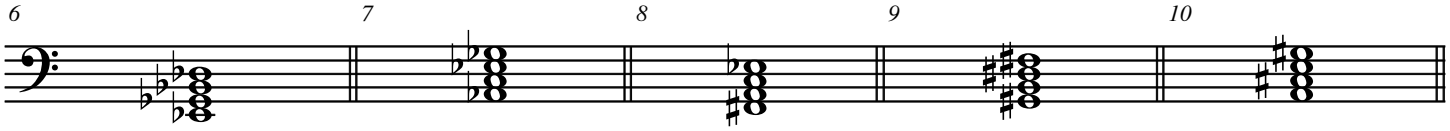

You have been given a set of chord roots and qualities. Draw the indicated chords.

Ebmm AbMm F#dd G#mm AMM

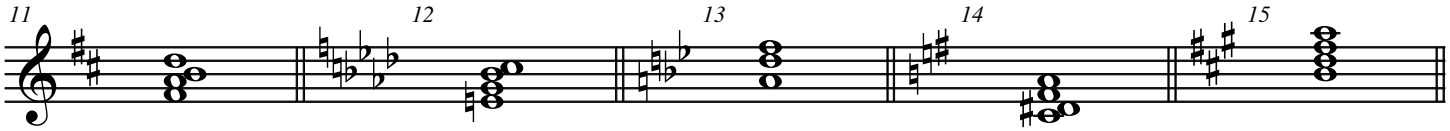

You have been given a set of chords and key signatures. Provide the correct Roman numeral for each chord, showing function (root and quality) and inversion.

D: vi^{4}_{3} f: V^{6}_{5} Bb: iii^{6}_{4} e: vii^{o4}_{2} A: ii^{7}

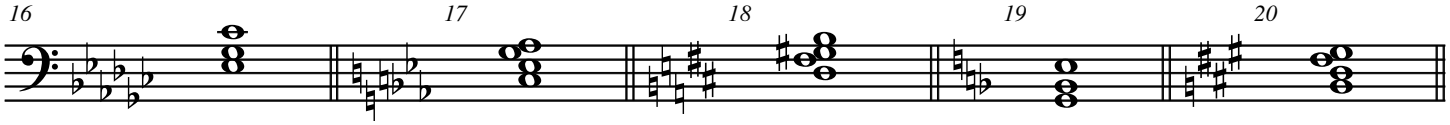

You have been given a set of key signatures and Roman numerals. Draw the chord represented by each Roman numeral, in the indicated inversion.

eb: VI^{6} Eb: IV^{6}_{5} b: $vi^{\emptyset 4}_{3}$ F: vii^{o6} f#: $ii^{\emptyset 6}_{5}$